Name the Quadrilaterals
Version 2

Name:_____

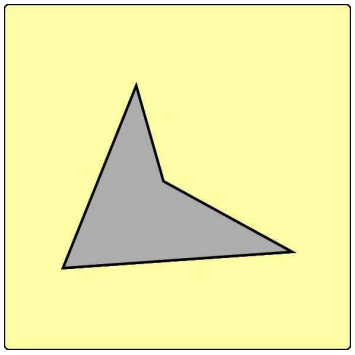

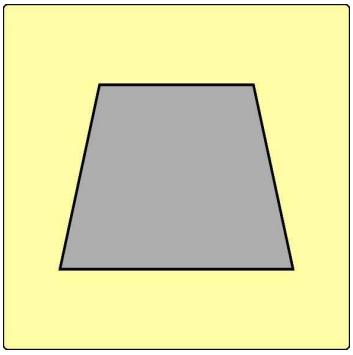

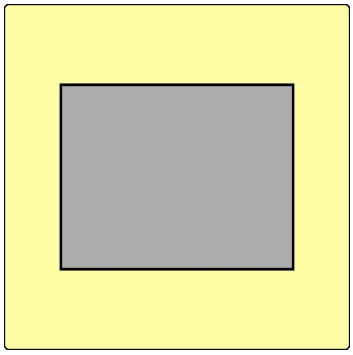

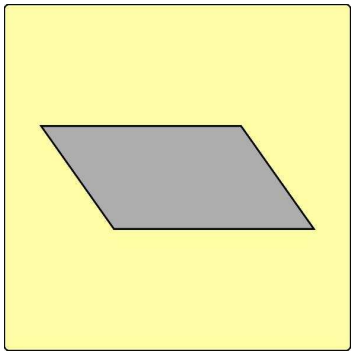

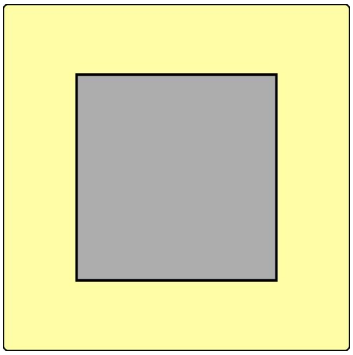

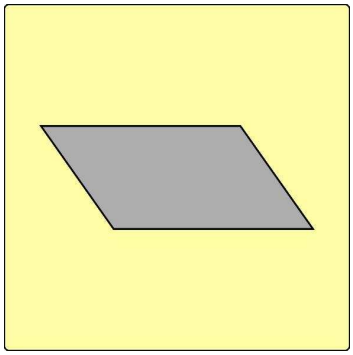

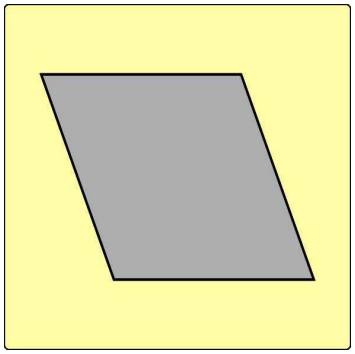

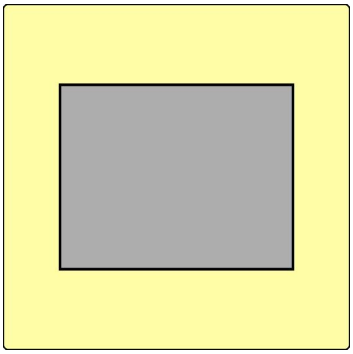

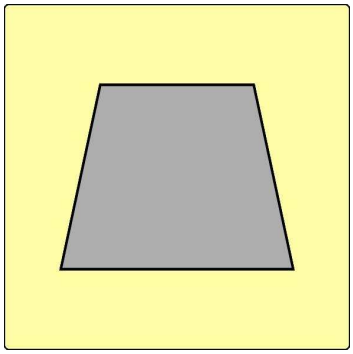

Label each quadrilateral as Square, Rhombus, Parallelogram, Trapezoid or Quadrilateral.

Copyright © 2008-2011 DadsWorksheets.com
Free for personal or classroom use provided this notice is preserved.

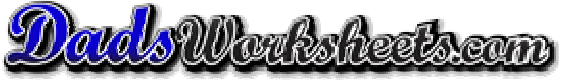